# BENG 186B Winter 2024

# Quiz 3

Friday, March 8, 2024

*Last Name, First Name:* _____

- This quiz is on-line, open-book, and open-notes. You may use a calculator or an equivalent program, but web search is prohibited. You may follow electronic links from Canvas or the class web pages, but not any further. **No collaboration or communication in any form is allowed**, except for questions to the instructor and TAs.
- The quiz is due March 8, 2024 at 11:59pm, over Canvas. It should approximately take 2 hours to complete, but there is no time limit other than the submission deadline. Do not discuss any quiz-related material among yourselves before or after you have completed your quiz, and until the submission deadline has passed.
- There are 4 problems. Points for each problem are given in **[brackets]**. There are 100 points total.

1.

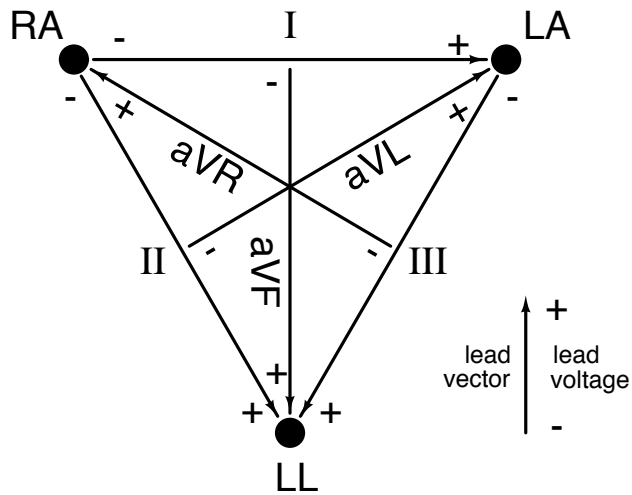

**[20 pts]** Consider Einthoven's triangle of the frontal electrocardiogram (ECG) for the three electrodes RA, LA and LL shown below. The triangle is equilateral and the augmented lead vectors (aVR, aVL, and aVF) bisect the bipolar lead vectors (I, II, and III).

(a) [8 pts] You are given an instrument that outputs the six-lead frontal ECG. However, four of the leads are malfunctioning, and only leads I and aVF provide useful outputs. Reconstruct the missing leads of the frontal ECG from the lead I and lead aVF outputs:

II =

III =

aVR =

aVL =

(b) [2 pts] Can you reconstruct the Wilson Central Terminal (WCT) from the leads I and aVF as well? Explain.

(c) [10 pts] You find that lead I measures zero, and lead aVF measures 1 mV. Estimate the direction and magnitude of the cardiac vector in the frontal plane. You may assume the distance between shoulders of the subject is roughly 60 cm.

2.

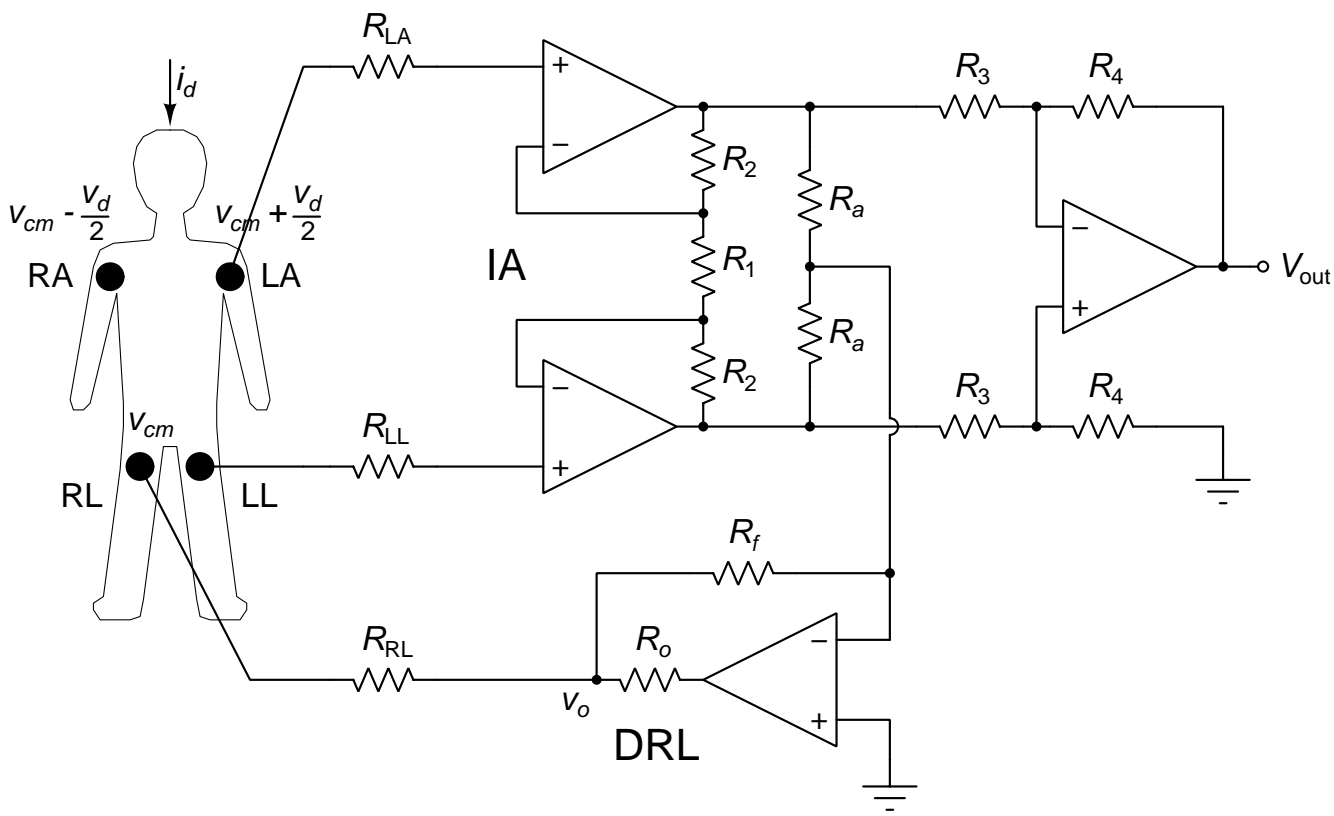

**[35 pts]** An instrumentation amplifier (IA) and driven right leg (DRL) amplifier are connected as shown below to record a single-lead electrocardiogram while actively grounding the body. The electrode-skin interface resistances are $R_{LA} = 100$ kΩ, $R_{LL} = 80$ kΩ, and $R_{RL} = 120$ kΩ. All opamps are ideal with infinite input impedance, and with supply voltages $V^+ = +3$V and $V^- = -3$V. The IA resistances are $R_1 = 1$ kΩ $R_2 = 499.5$ kΩ, $R_3 = 5$ kΩ and $R_4 = 50$ kΩ, all with 0.1 % tolerance. The DRL resistances are $R_a = 2$ kΩ, $R_f = 999$ kΩ, and $R_o = 5$ MΩ.

(a) [5 pts] What ECG lead does the IA output $V_{out}$ represent, and with what voltage gain?

(b) [5 pts] Find the common-mode rejection ratio (CMRR) of the IA.

(c) [5 pts] Now consider that the IA is subject to an input capacitance of 10 pF on both the non-inverting and inverting nodes. Find the effective CMRR of the system for line noise at 60 Hz frequency.

(d) [10 pts] For a 60 Hz displacement current $i_d$ with 20 $\mu$A amplitude entering the body, find the amplitude of the common-mode voltage $v_{cm}$ in the body, with the DRL connection as shown. How much improvement does the DRL active grounding offer over a passive ground connection to the RL electrode?

(e) [5 pts] The amplitude of the differential signal $v_d$ on the ECG lead is 1 mV. Find the corresponding signal-to-noise ratio (SNR) at the output of the instrumentation amplifier.

(f) [5 pts] What is the maximum magnitude of the short-circuit current that may enter the subject's body? Explain.

3.

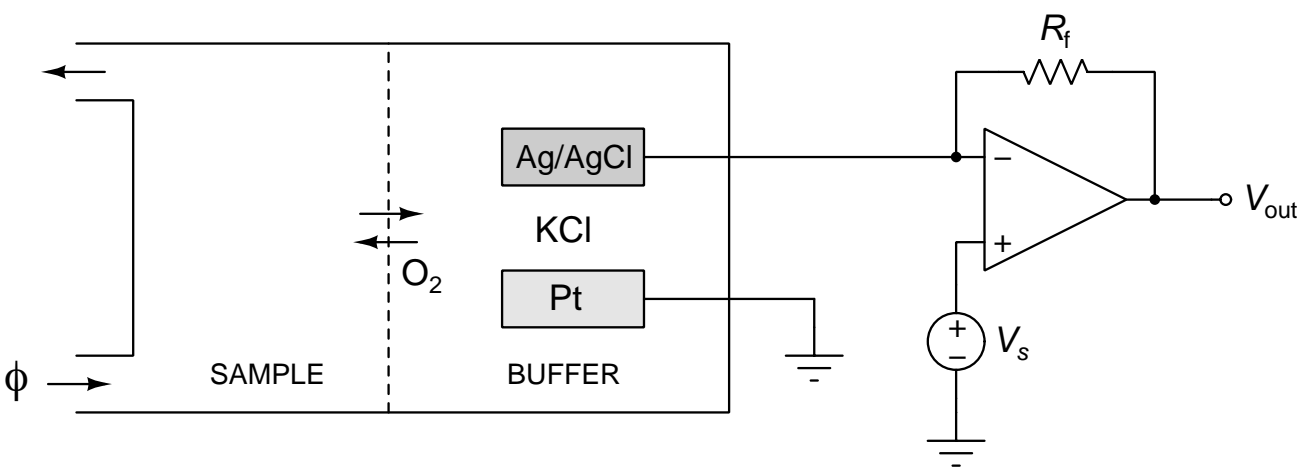

**[20 pts]** Consider the $PO_2$ sensor below consisting of a Clark electrode and a transimpedance amplifier (TIA). The flow rate $\phi$ of the sample through the chamber is maintained constant at 1 mL/s, the solution in the buffer is 1 mol/L KCl, and the value of the TIA resistance is $R_f = 1$ MΩ. The following equations may be useful:

$$\mathrm{O_2 + 2\,H_2O + 4\,e^- \rightleftharpoons 2\,H_2O_2 + 4\,e^- \rightleftharpoons 4\,(OH)^-}$$

$$\mathrm{4\,(OH)^- + 4\,KCl \rightleftharpoons 4\,KOH + 4\,Cl^-}$$

$$\mathrm{4\,Ag + 4\,Cl^- \rightleftharpoons 4\,AgCl + 4\,e^-}$$

$$I = 4\,F\,[O_2]\,\phi$$

where $F = 96{,}500$ C/mol is the Faraday constant.

(a) [5 pts] Find the source voltage $V_s$ necessary to operate the Clark sensor in its linear region. Explain.

(b) [5 pts] Find the sensitivity of the voltage output $V_{out}$ to oxygen concentration $[O_2]$ in the sample at steady-state.

(c) [5 pts] What output voltage $V_{out}$ do you expect when there is no oxygen present? Explain.

(d) [5 pts] For every mol of $O_2$, how many moles of Ag get consumed in the Ag/AgCl electrode? Explain.

4. **[25 pts]** Circle the **best answer (only one answer per question)**:

   (a) [4 pts] The resonance frequency of the external fluid-filled catheter tube depends on:

      i. Mass density of the fluid
      ii. Air in the fluid
      iii. Diameter of the tube
      iv. All of the above
      v. None of the above

   (b) [4 pts] An electromagnetic flowmeter measures:

      i. Cardiac output
      ii. Blood velocity
      iii. Saturation of carbon dioxide
      iv. All of the above
      v. None of the above

   (c) [4 pts] The Severinghaus electrode:

      i. Measures concentration of oxygen in a sample
      ii. Requires a membrane semi-permeable to carbon dioxide separating the sample from a bicarbonate reference solution
      iii. Requires a steady flow of the specimen through the sample chamber
      iv. All of the above
      v. None of the above

   (d) [4 pts] A chemical fibrosensor:

      i. Is a type of optical sensor
      ii. Is capable of measuring fluorescence
      iii. Is subject to Beer's law of volume absorptivity
      iv. All of the above
      v. None of the above

(e) [9 pts] Indicate for each statement below whether it is true or false:

i. **TRUE / FALSE**: The electric field for a current monopole falls off as one over distance squared, $1/r^2$.

ii. **TRUE / FALSE**: Twisted pair wiring between the electrodes and the instrumentation for biopotential measurement reduces differential interference.

iii. **TRUE / FALSE**: A microtipped manometer gives a direct measure of the blood pressure waveform.

iv. **TRUE / FALSE**: The sphygmomanometer registers systolic and diastolic blood pressure along with heart rate.

v. **TRUE / FALSE**: Indicator-dilution methods offer non-invasive means to measure cardiac output.

vi. **TRUE / FALSE**: The Doppler flowmeter transduces blood velocity into a frequency shift between transmitter and receiver.

vii. **TRUE / FALSE**: Partial pressure and saturation of blood gases are directly related to each other.

viii. **TRUE / FALSE**: Double correlated sampling allows to remove a constant measurement offset from a bioinstrument.

ix. **TRUE / FALSE**: Pulse oxymetry leverages the pulsative flow of blood in the vasculature to measure both heart rate and oxygen saturation non-invasively.